Ile poszczególnych rysunków jest w diagramie? Wpisz liczby w okienka.
Pokoloruj obrazki, których jest po siedem.

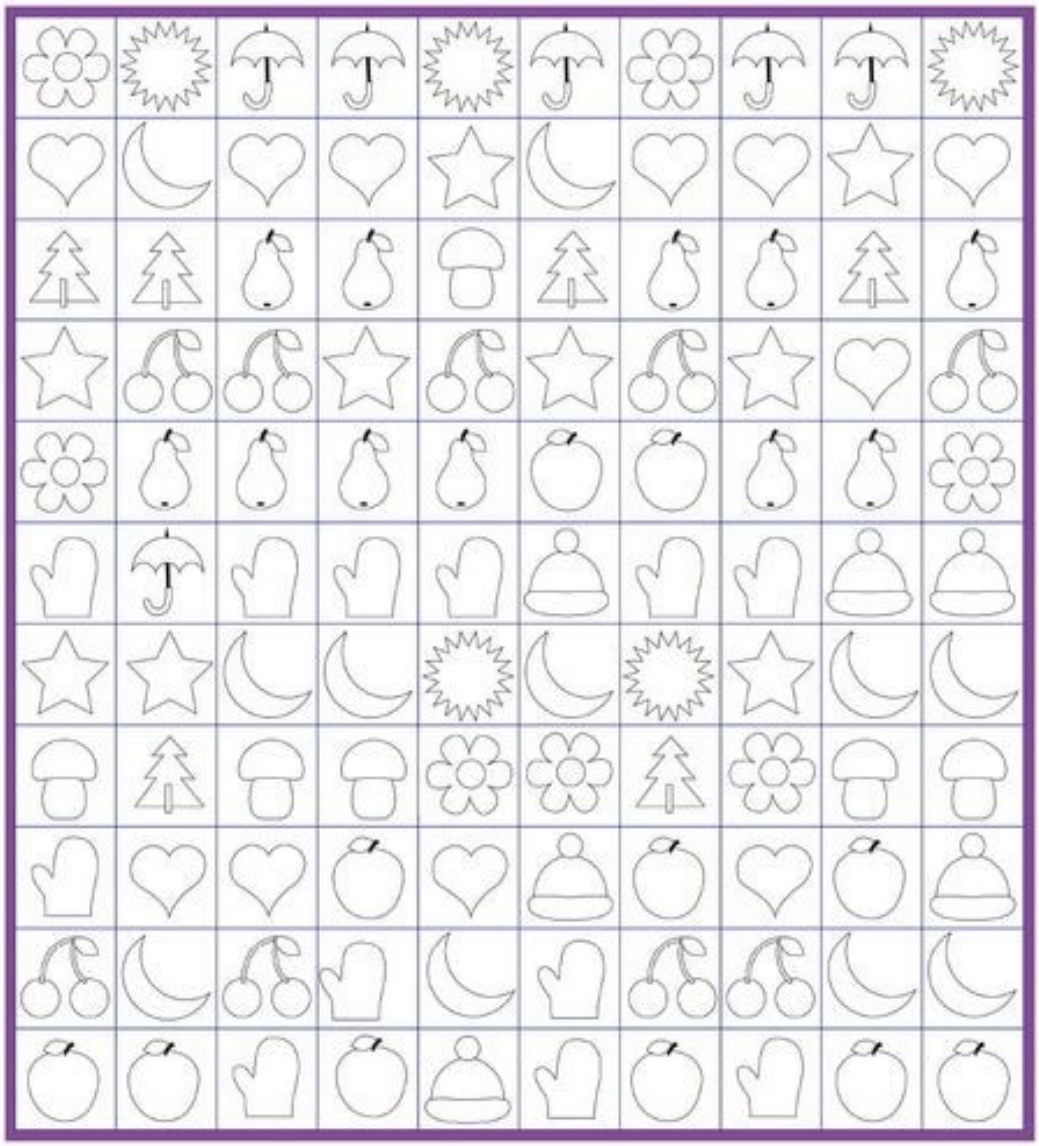

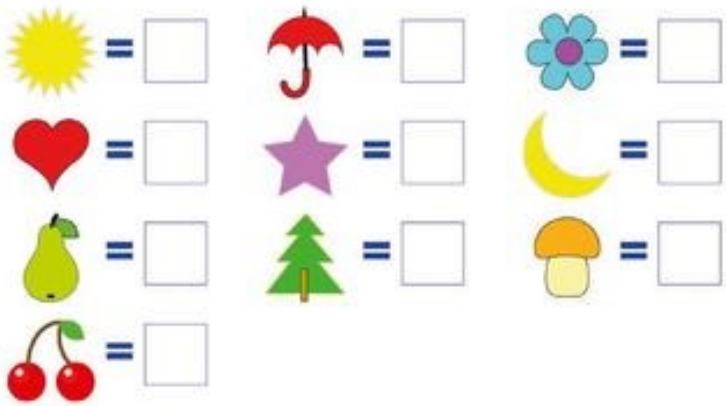

Kodowanie bez ekranu___Arkusz dla przedszkolaka

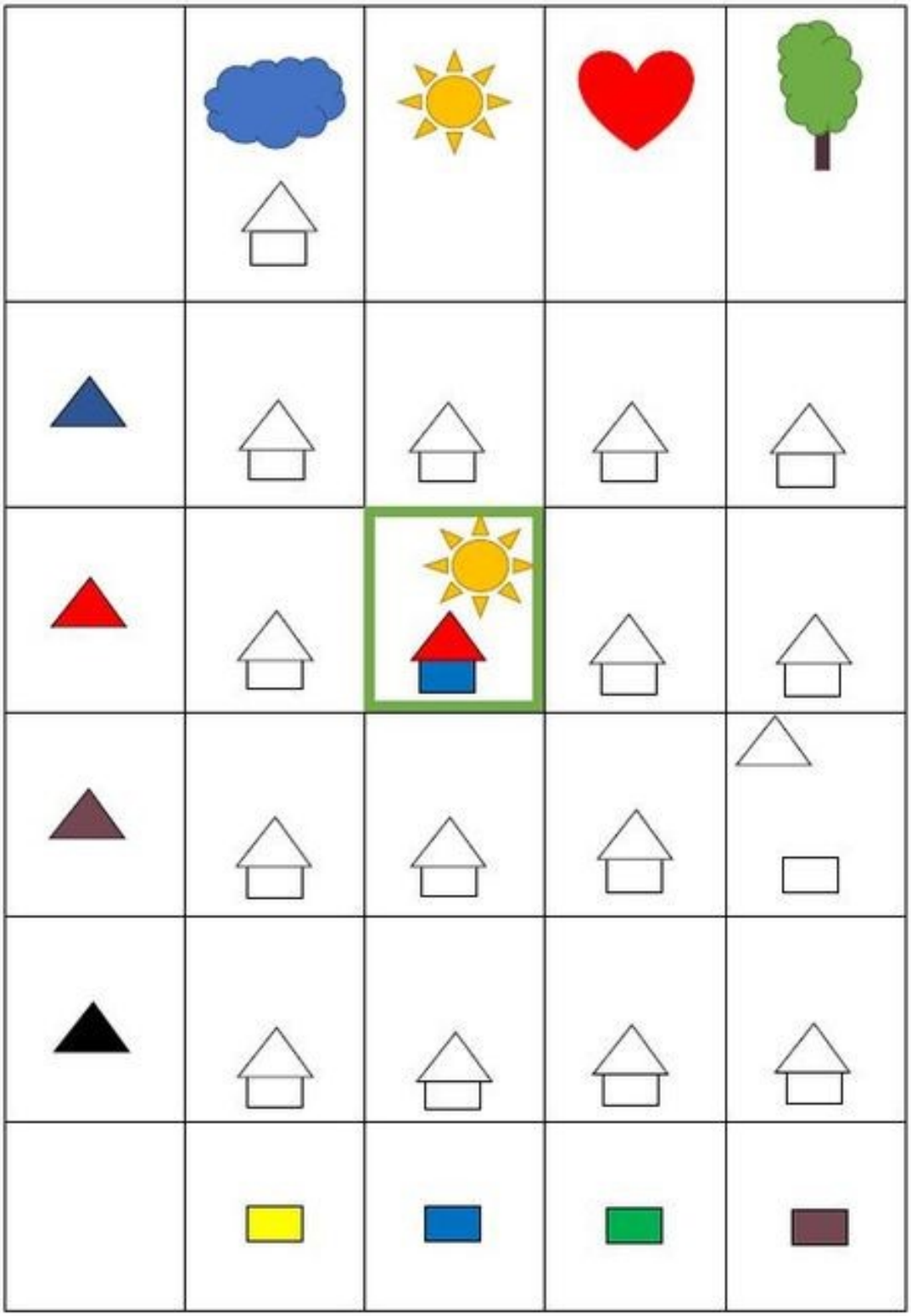

Rozetnij kartę. Uzupełnij sudoku.

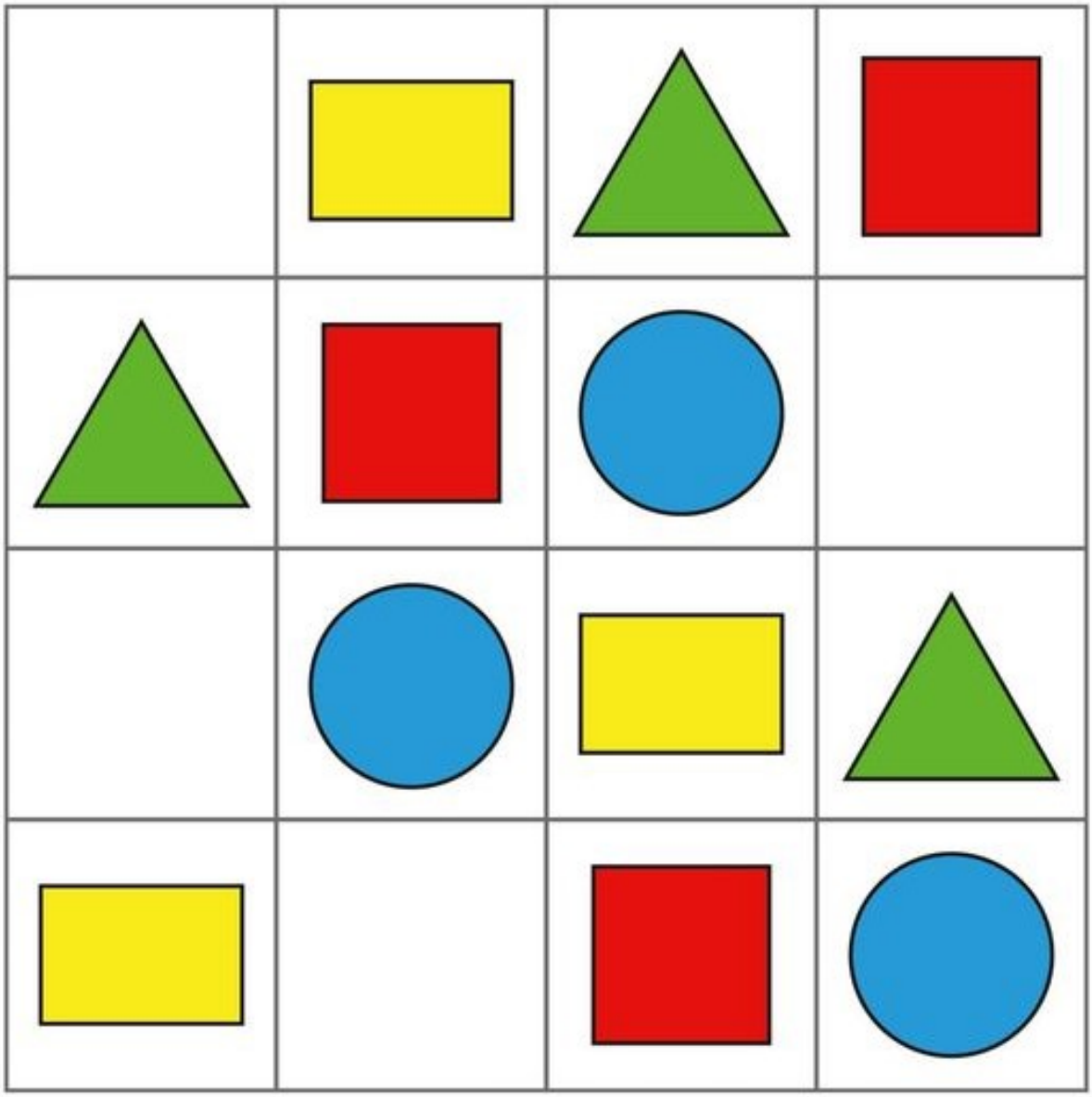

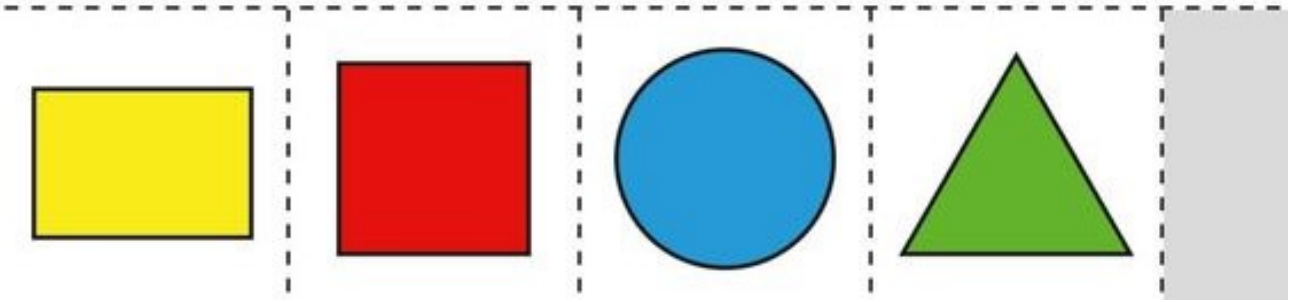

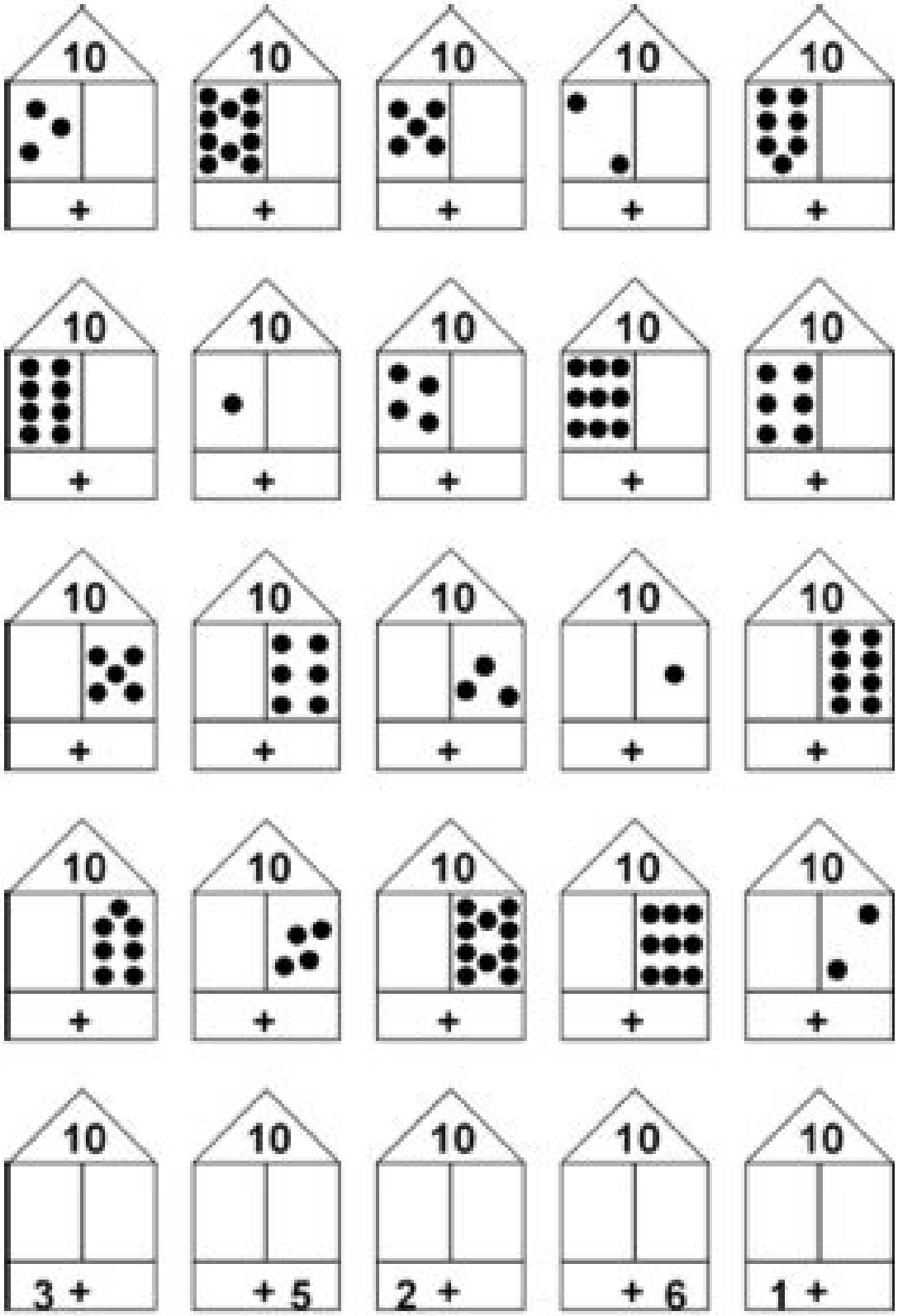
10
+
3 +
+ 5
2 +
+ 6
1 +

	A	B	C	D	E	F	G	H	I	J
1										
2										
3										
4										
5										
6										
7										
8										
9										
10										

D 2			

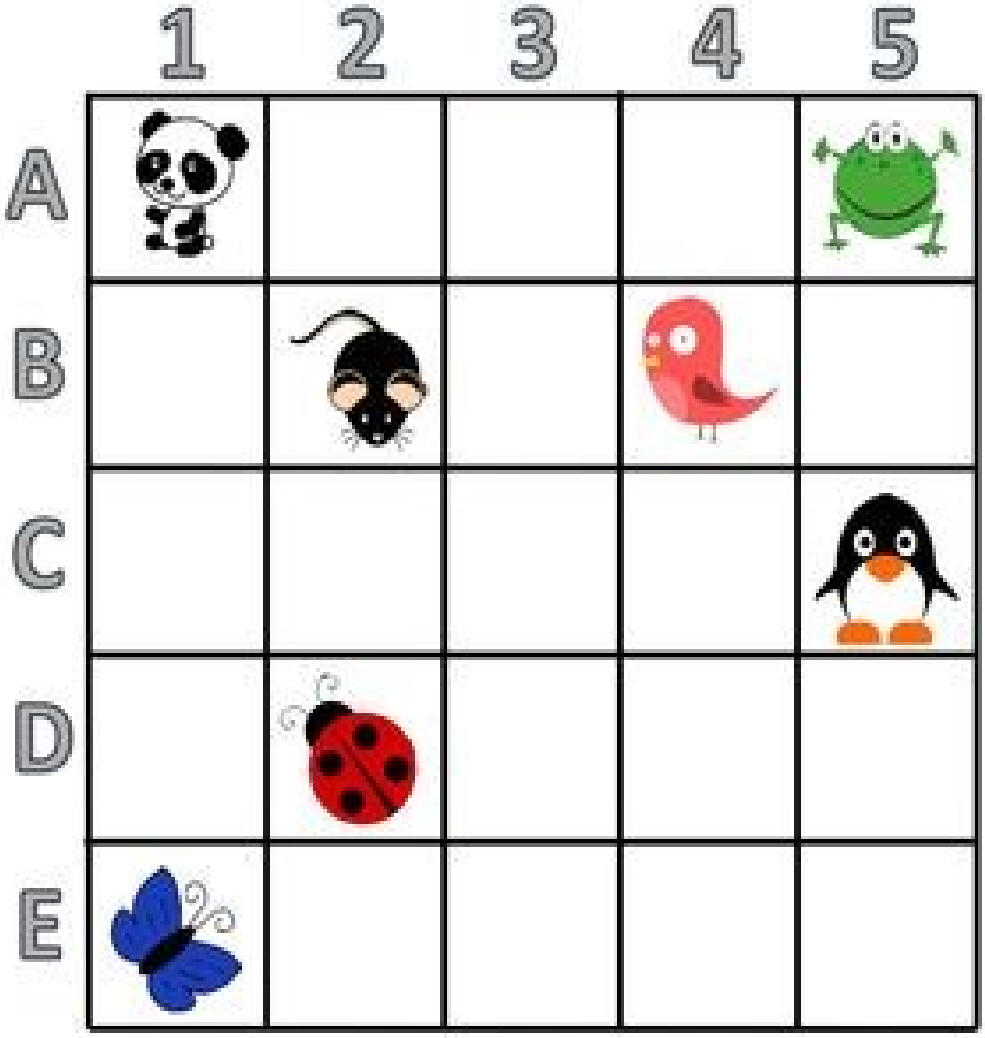

Czy to prawda?

Pingwin jest na polu C5. Tak/Nie

Mysz jest na polu B1. Tak/Nie

Ptak jest na polu B4. Tak/Nie

Motyl jest na polu D3. Tak/Nie